Problèmes de masse

Mathématiques

www.monecole.fr

1

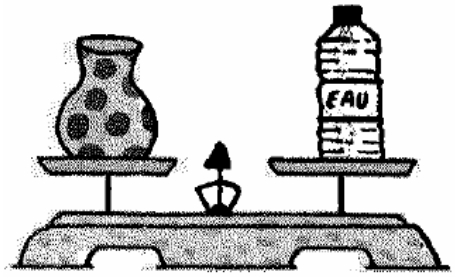

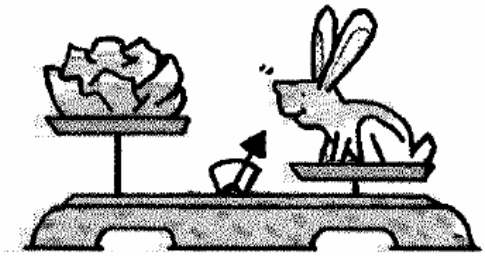

Entoure l'objet le plus lourd.

Le vase ou la bouteille d'eau ?

La salade ou le lapin ?

2

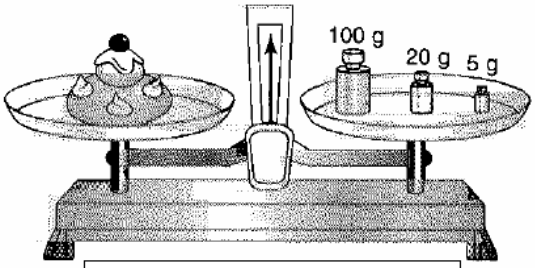

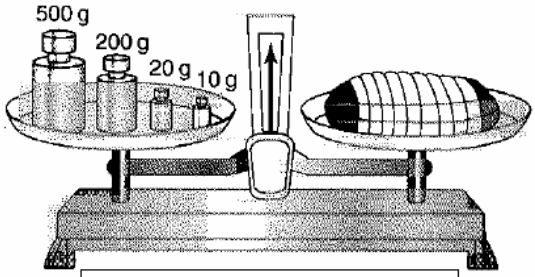

Calcule la masse du gâteau et de la viande.

....

3

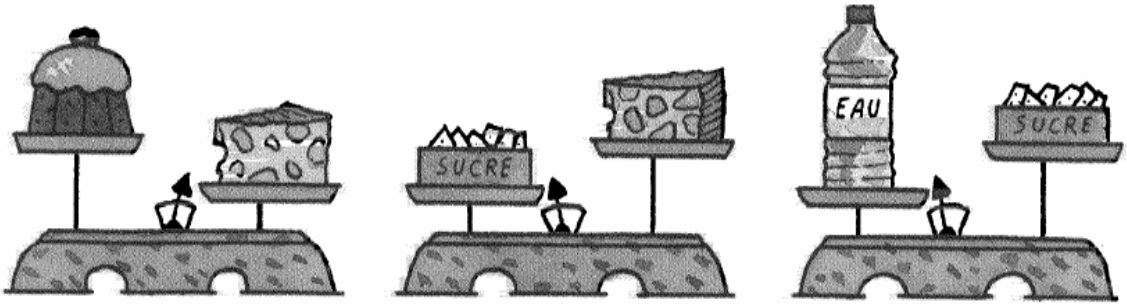

Regarde bien le dessin des balaces et range les objets du plus léger au plus lourd.

1

2

3.

4.